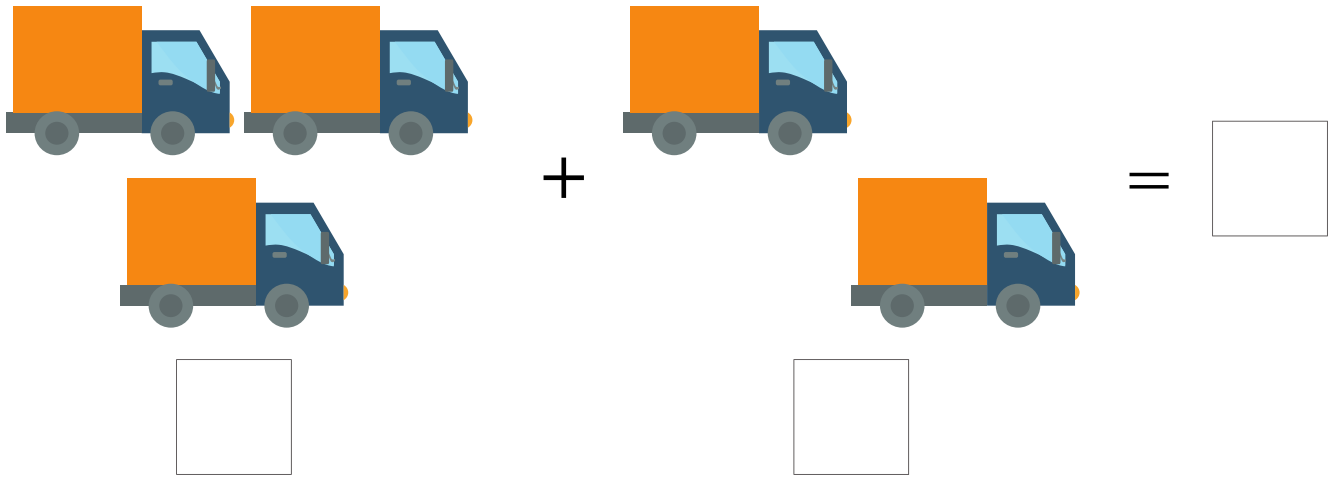


Name: _____


Date: _____

Vehicle Addition


Count the vehicles to complete the addition problem. Write your answer in the box.



Two rows of trucks. The first row has two trucks. The second row has one truck. A plus sign is between the two rows. The third row has one truck. The fourth row has one truck. An equals sign is to the right of the second row, followed by a square box.



Two rows of tractors. The first row has two tractors. The second row has two tractors. A plus sign is between the two rows. The third row has two tractors. The fourth row has two tractors. An equals sign is to the right of the second row, followed by a square box.



Two rows of taxis. The first row has two taxis. The second row has one taxi. A plus sign is between the two rows. The third row has two taxis. The fourth row has two taxis. An equals sign is to the right of the second row, followed by a square box.