Name: _____ Date: _____

Horizontal Addition

Read the problem. Write the answer on the line.

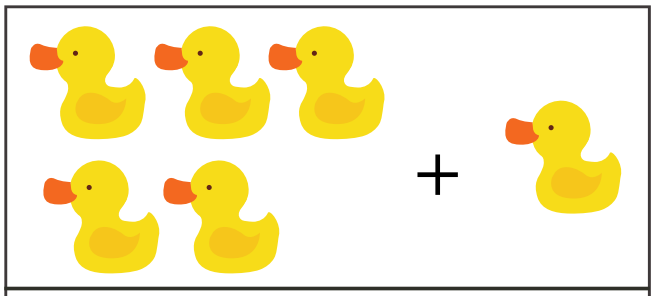

5 + 1 =

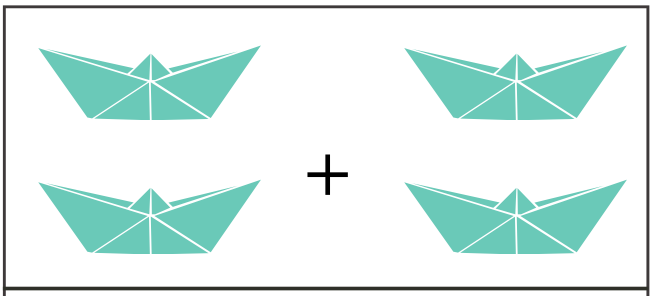

2 + 2 =

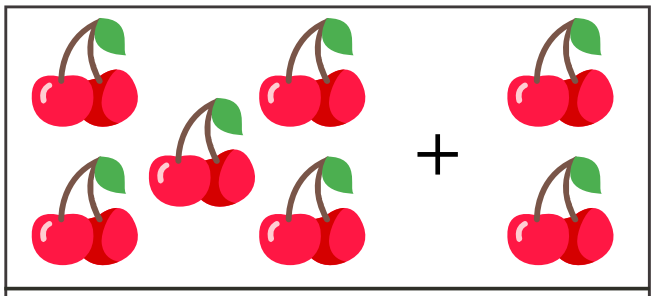

5 + 2 =

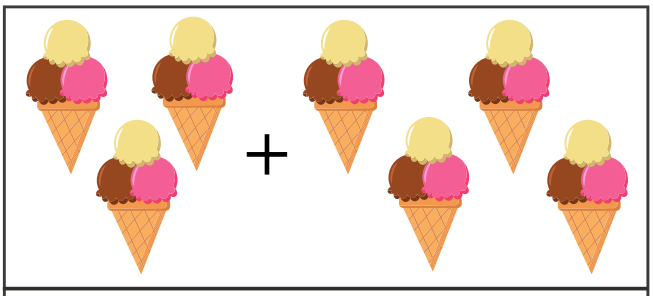

3 + 4 =

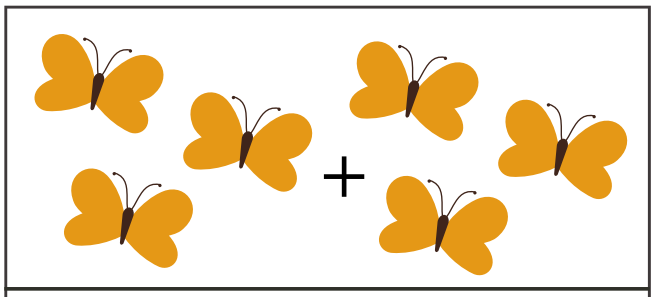

3 + 3 =

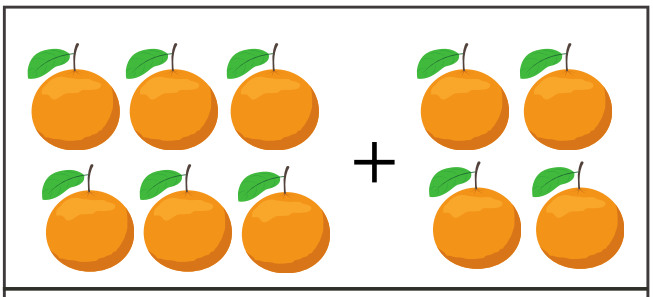

6 + 4 =

copyright © 2020 www.terateacher.com all rights reserved